Maths LOGIC problem 2

Name :_____

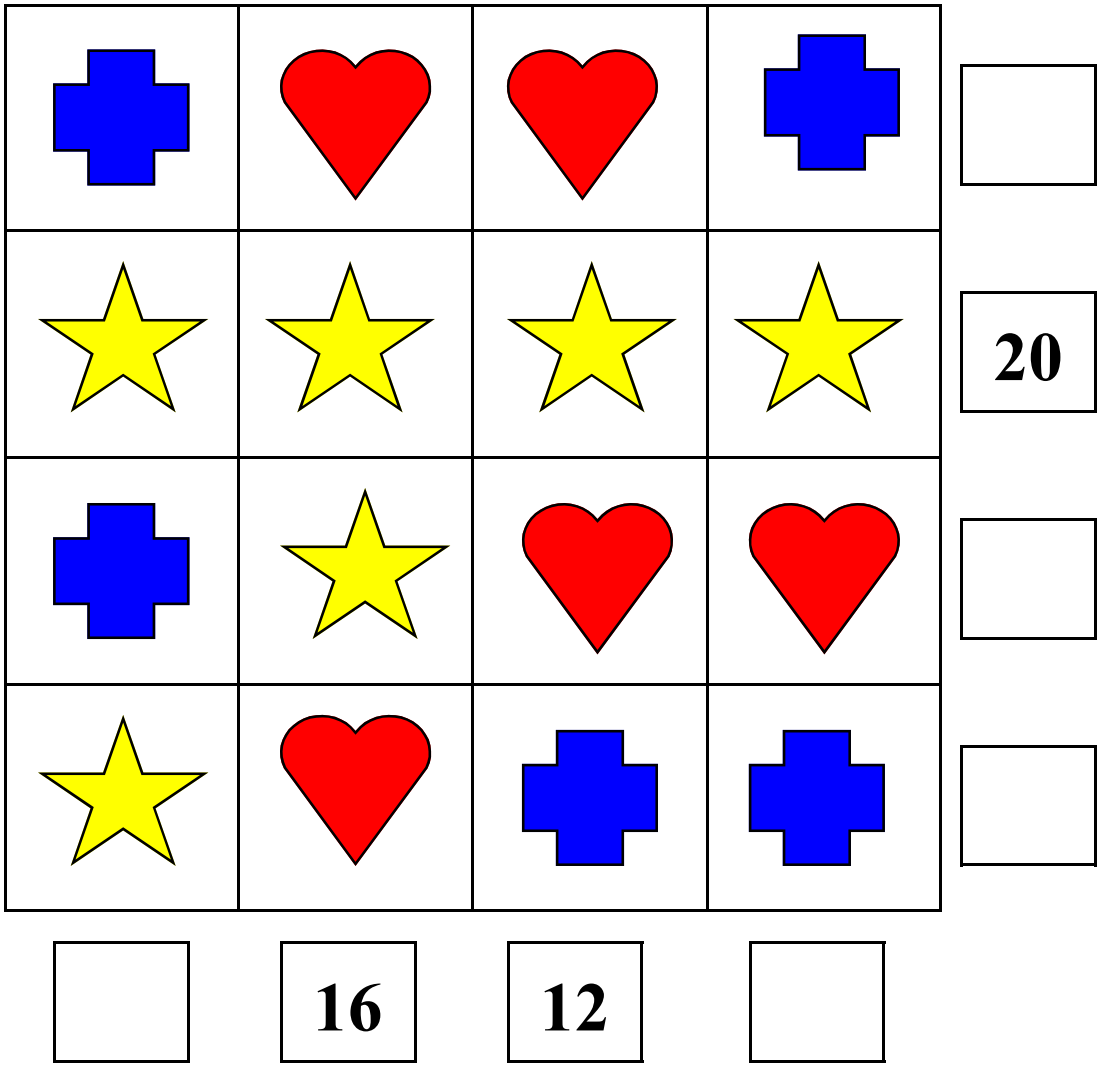

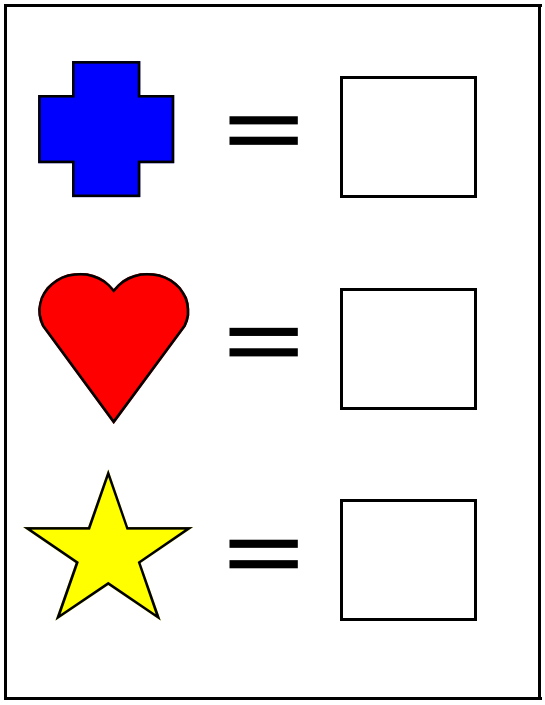

Each shape represents a number.

The numbers shown are the totals of the numbers in the row or column.

Find the totals of the remaining rows and columns.